MEASUREMENTS

INSTRUCTIONS

Use the pictures to answer the questions below. Use the following example to help you.

EXAMPLE

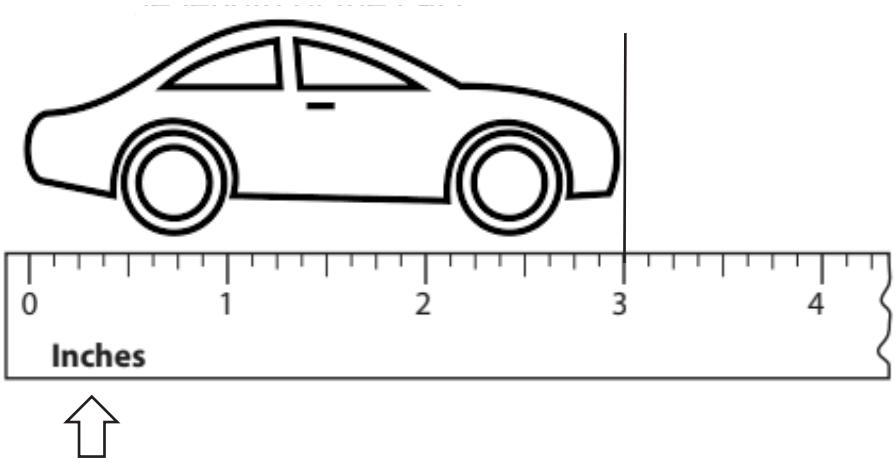

What is the length of the car?

Draw a straight line down to help you measure.

Look for the units used on the ruler.

Toy car = 3 inches

1. 1 foot =
   a. 10 inches
   b. 12 inches
   c. 36 inches
   d. 100 inches

2. 1 meter =
   a. 1 centimeter
   b. 10 centimeters
   c. 100 centimeters
   d. 1,000 centimeters

3.

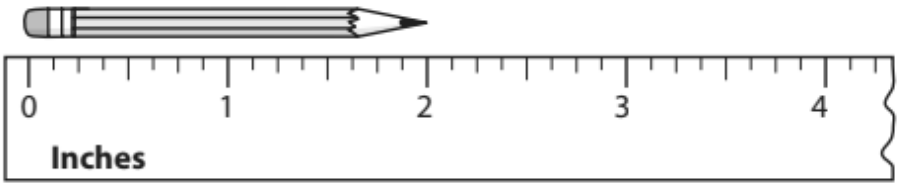

What is the length of the pencil?
   a. 1 inch
   b. 2 inches
   c. 3 inches
   d. 4 inches

The Princeton Review is not affiliated with Princeton University. Copyright © 2020 by TPR Education IP Holdings, LLC. All Rights Reserved.

MEASUREMENTS

4.

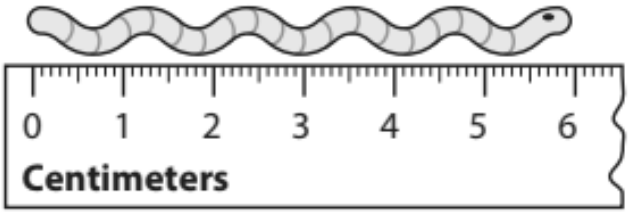

What is the length of this worm?
   a. 2 centimeters
   b. 3 centimeters
   c. 4 centimeters
   d. 6 centimeters

5.

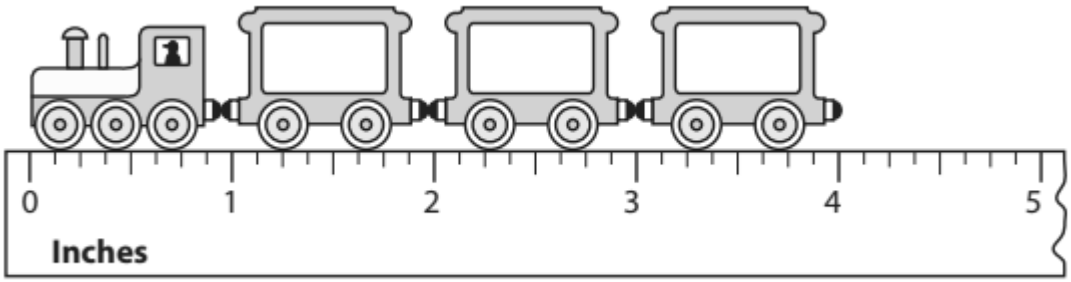

Willie and Linda are putting a train set together. Willie needs to measure the train cars. How long is this train?

6. Linda is putting together the train tracks. She needs to find a piece of train track that is 9 centimeters long. Use a ruler to draw a train track that is 9 centimeters long.

The Princeton Review is not affiliated with Princeton University. Copyright © 2020 by TPR Education IP Holdings, LLC. All Rights Reserved.